Date_____ Name_____

Lost and Found
Up to 10 Addition Sheet

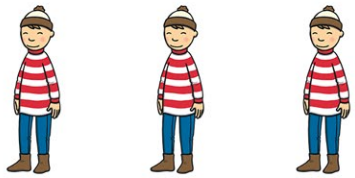

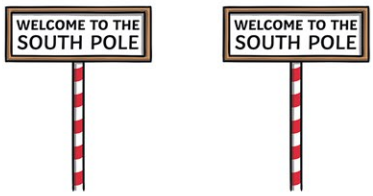

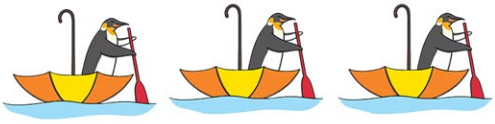

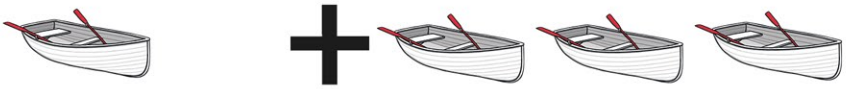

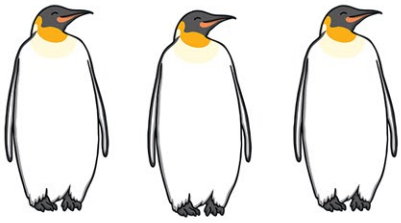

Write the answers in the circles.

twinkl www.twinkl.co.uk
Copyright © Twinkl Ltd